Ordinal Numbers

Racing Cars

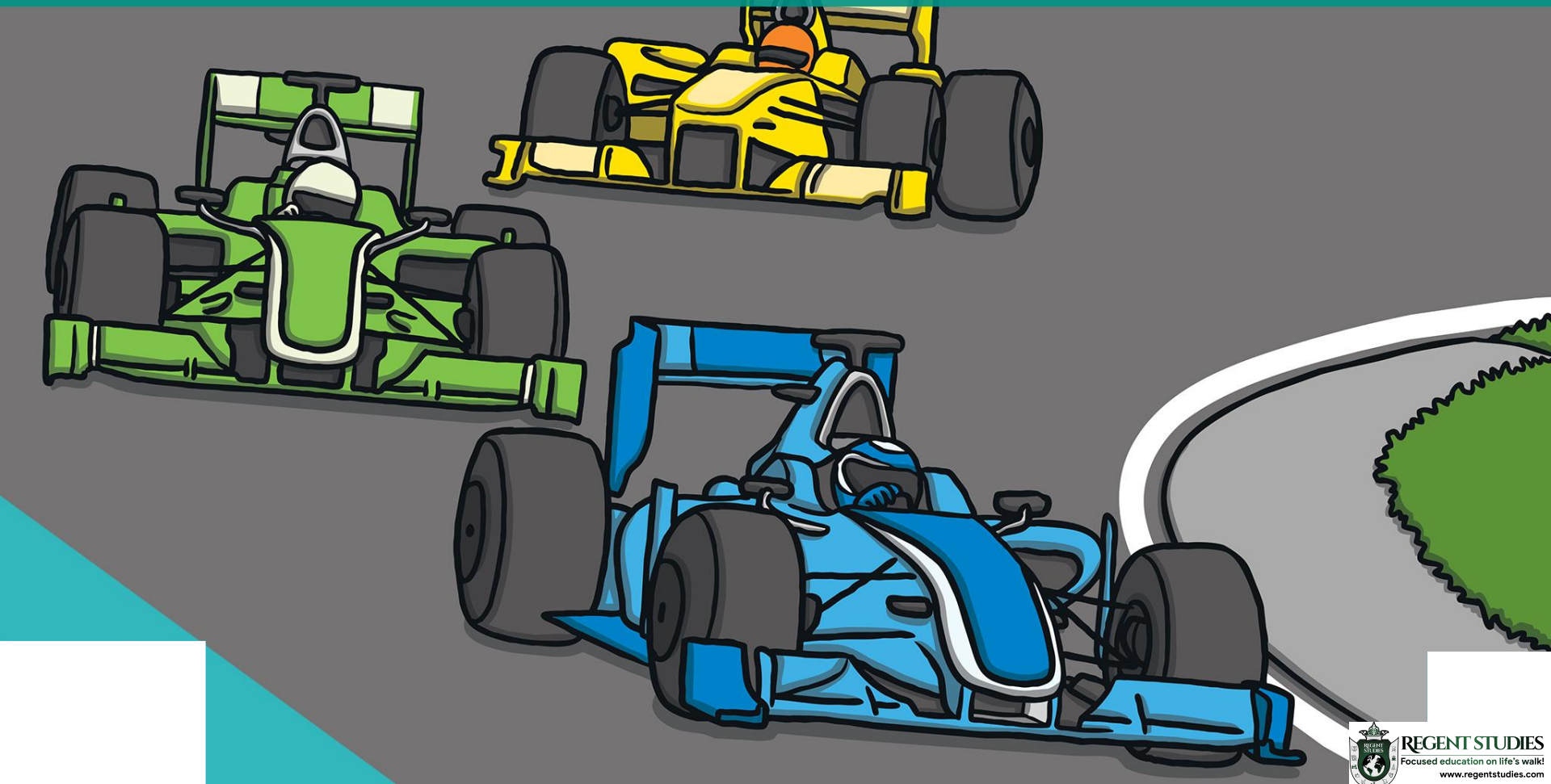

REGENT STUDIES
Focused education on life's walk!
www.regentstudies.com

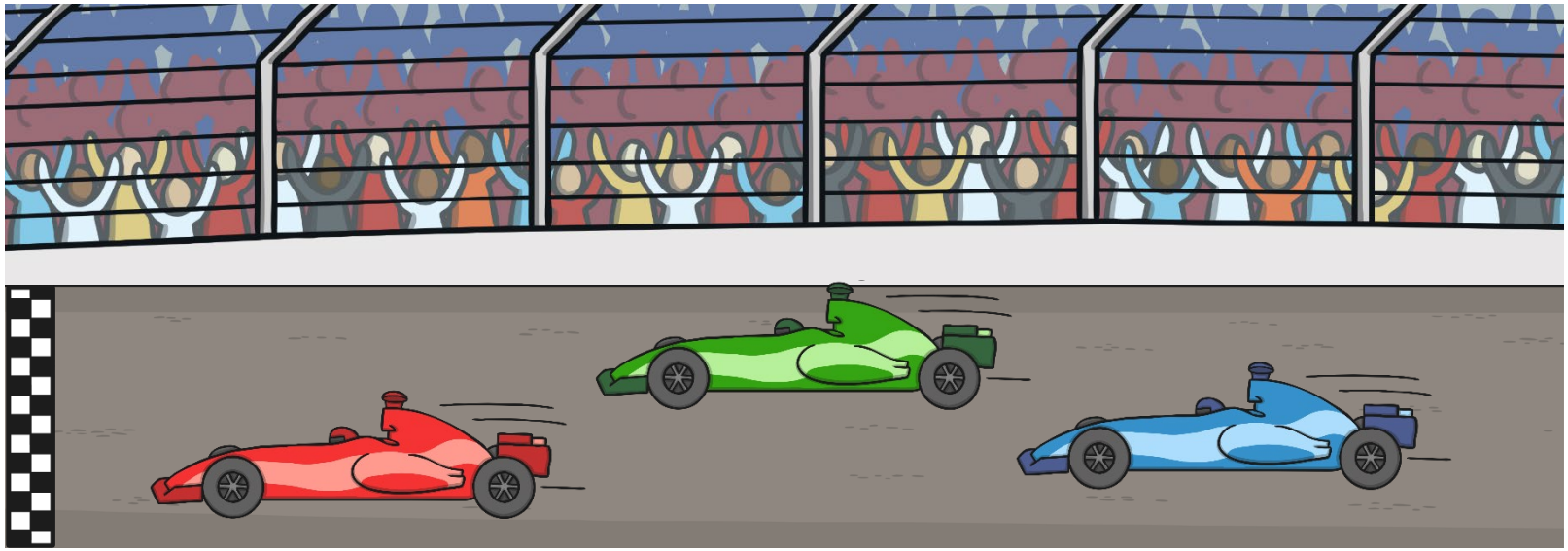

Which car is in 1st place?

The red car.

Which car is in 3rd place?

The blue car.

REGENT STUDIES
Focused education on life's walk!
www.regentstudies.com

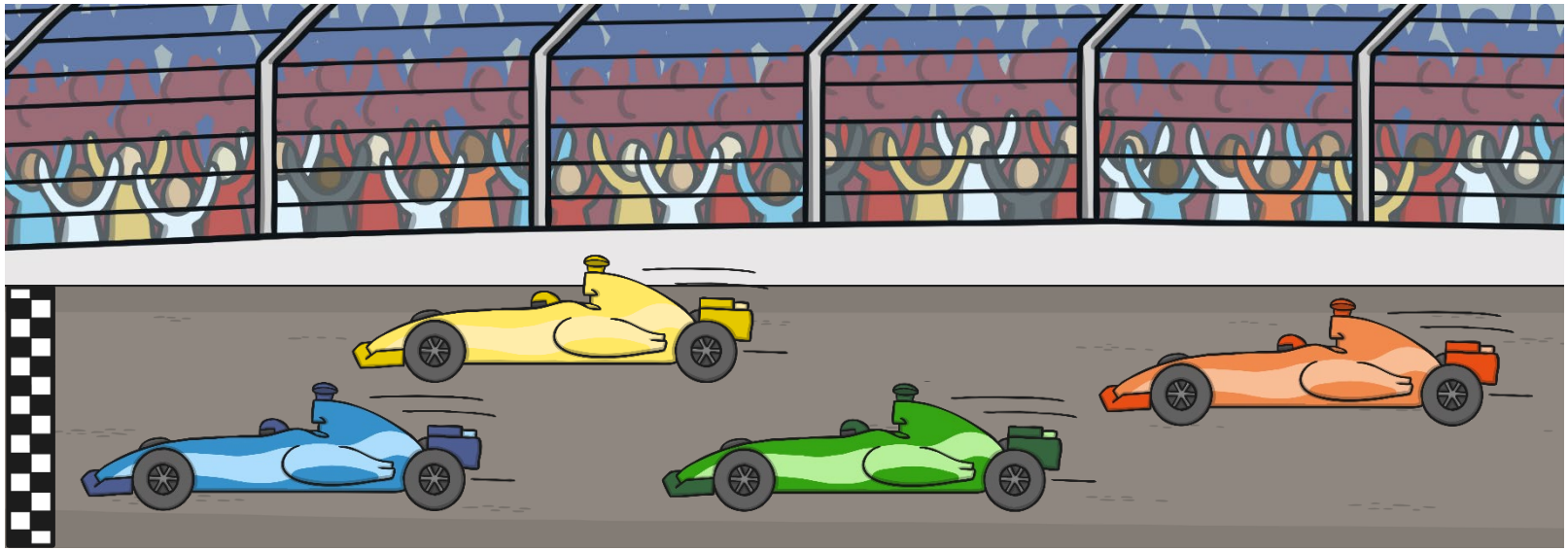

Which car is in second place?

The yellow car.

Which car is in fourth place?

The orange car.

REGENT STUDIES
Focused education on life's walk!
www.regentstudies.com

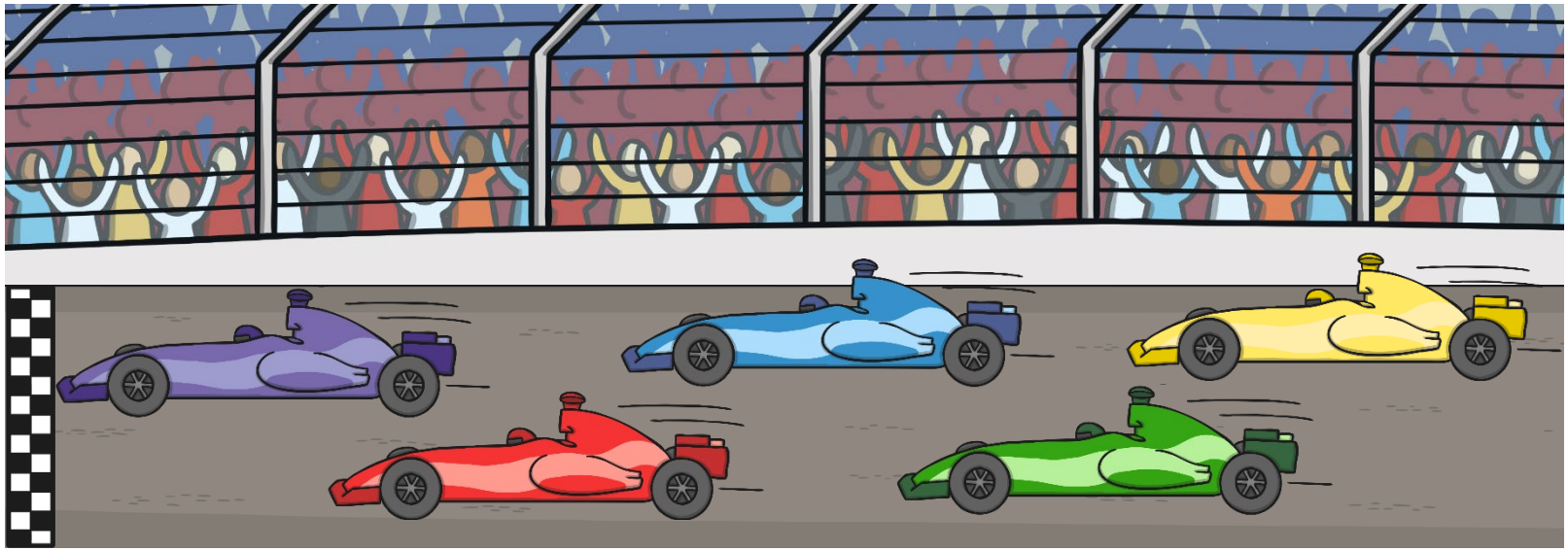

What place is the yellow car in?

5th place / fifth place

How many cars does the yellow car need to overtake to be in 3rd place?

2

REGENT STUDIES
Focused education on life's walk!
www.regentstudies.com

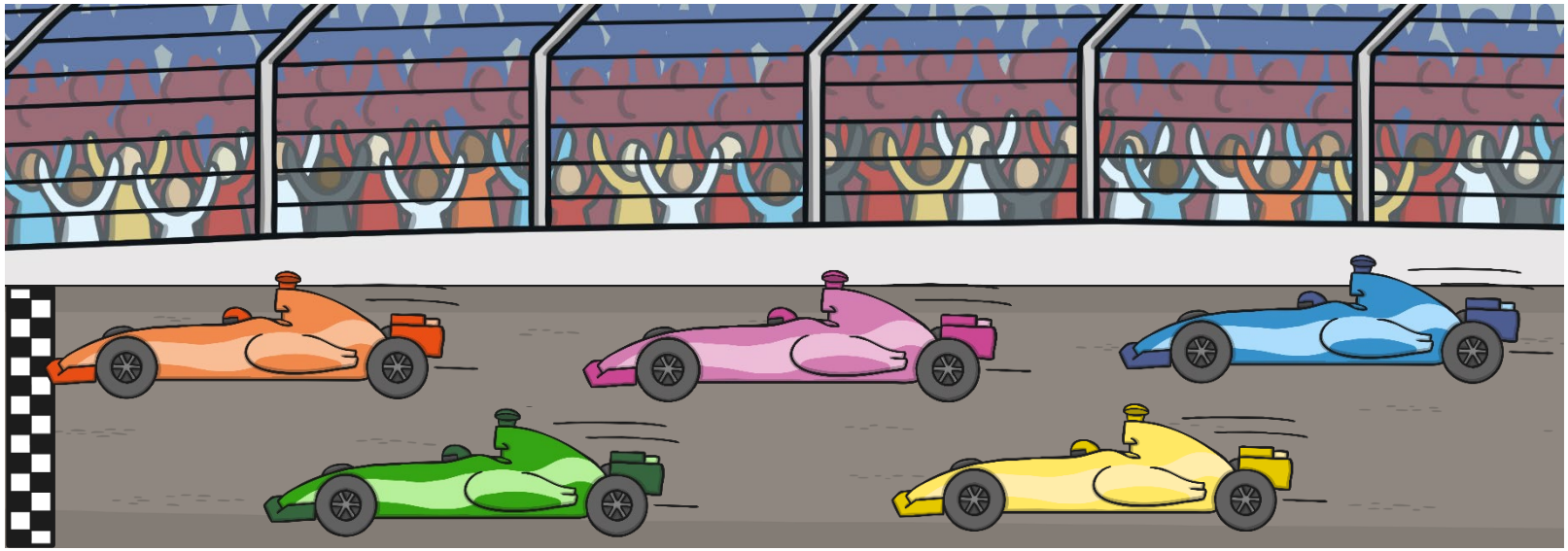

What place is the pink car in?

3rd place / third place

How many cars does the blue car need to overtake to be in 1st place?

4

REGENT STUDIES
Focused education on life's walk!
www.regentstudies.com

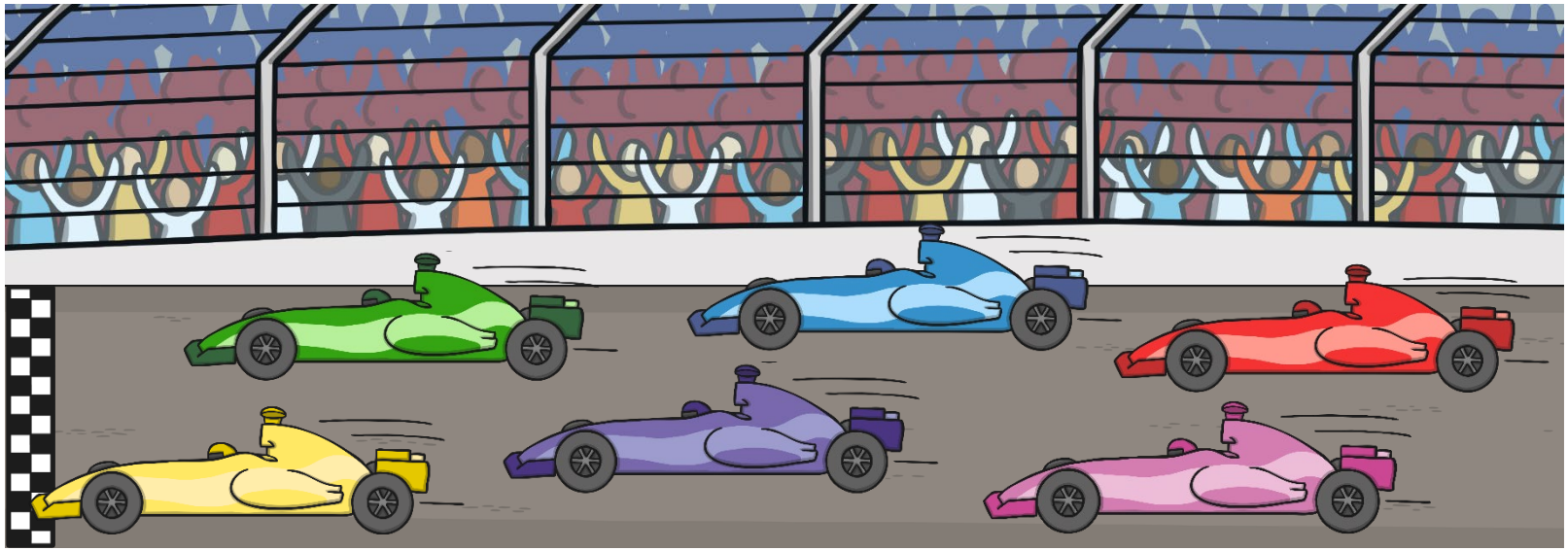

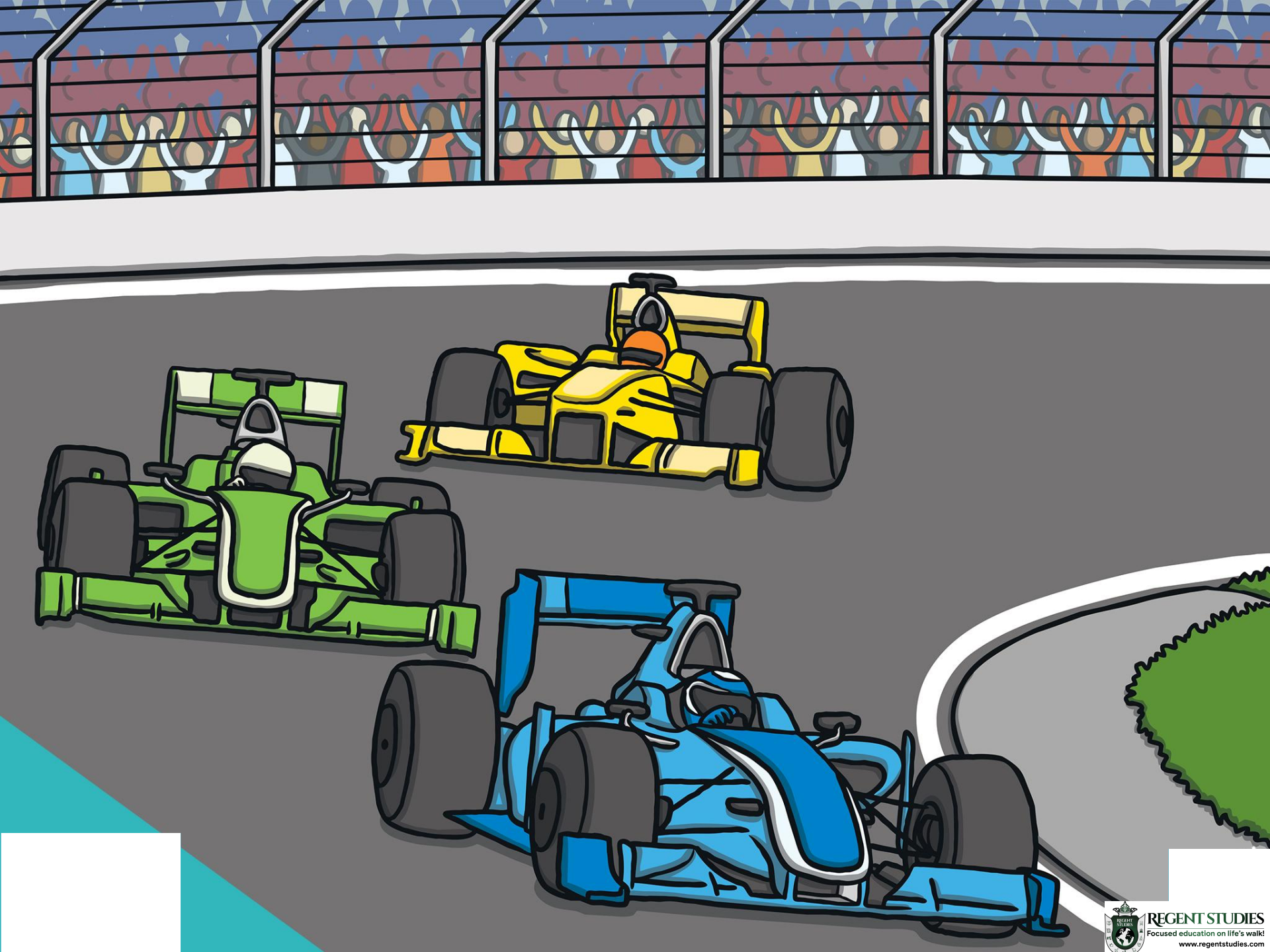

If the yellow car gets overtaken by 2 other cars, what place would it be in?

3rd place / third place

If the purple car gets overtaken by 3 other cars, what place would it be in?

6th place / sixth place

REGENT STUDIES
Focused education on life's walk!
www.regentstudies.com

REGENT STUDIES
Focused education on life's walk!
www.regentstudies.com